Körper

Ordne die Netze ihren jeweiligen Körpern zu!

a)	b)	c)	d)	e)	f)
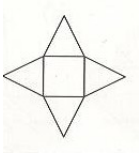	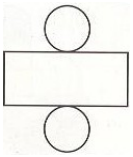	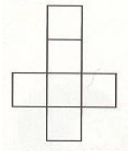	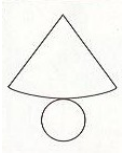	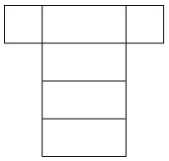	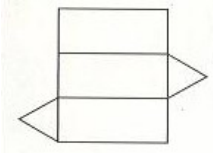

1.	2.	3.	4.	5.	6.
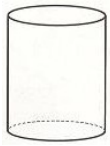	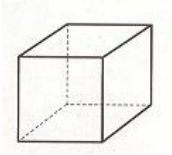	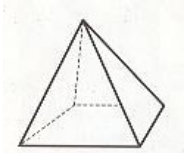	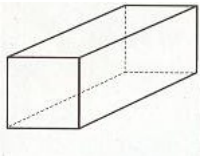	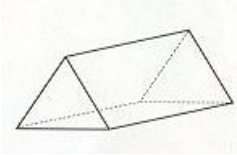	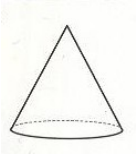

Wie heißen die Körper? Wie viele Ecken, Kanten und Begrenzungsflächen erkennst du?

Körper/ Name	Ecken	Kanten	□	▭	△	○	?
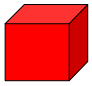 _____							
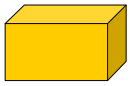 _____							
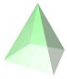 _____							
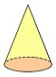 _____							
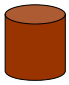 _____							
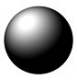 _____							