Baupläne von Würfelgebäude

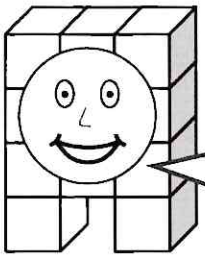

Der **Bauplan** zeigt, wie viele Würfel an einer Stelle übereinander gestapelt sind.

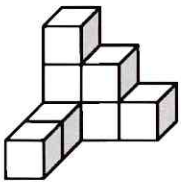

Bauplan

3	2	1
1		
1		

Aufgabe 1:

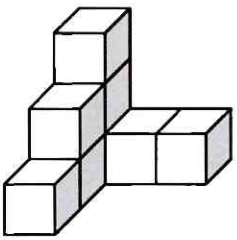

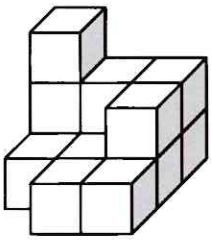

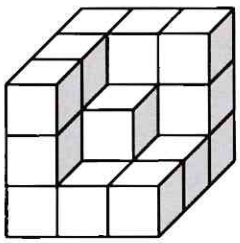

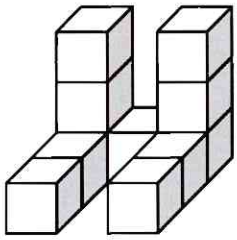

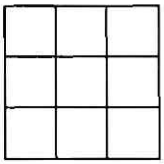

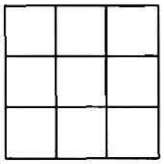

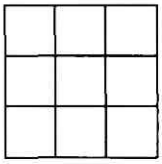

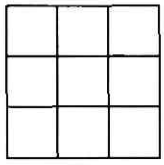

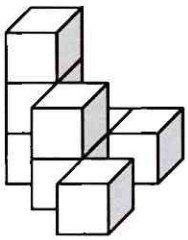

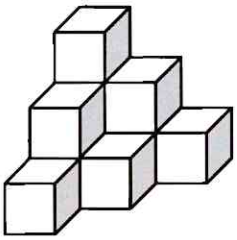

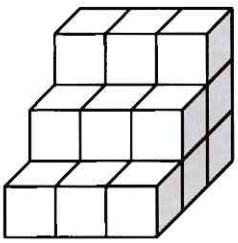

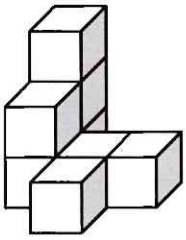

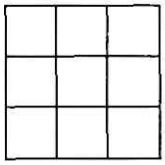

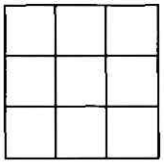

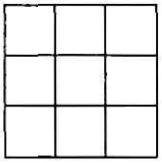

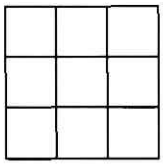

Fülle die Baupläne aus.

Aufgabe 2:

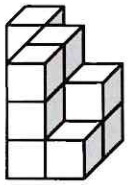

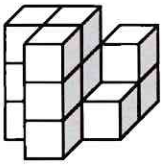

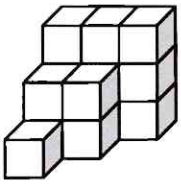

Verbinde die Würfelgebäude mit dem richtigen Bauplan.

3	3	3
2	2	
1		

3		
	3	2
	3	1

		2
3	3	1
	3	

© Matobe-Verlag – Nicole Kunz – Tel.: 02951-938973 – www.matobe-verlag.de

Baupläne von Würfelgebäude

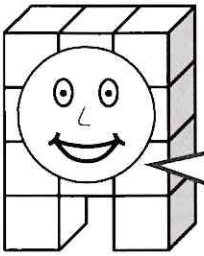

Der **Bauplan** zeigt, wie viele Würfel an einer Stelle übereinander gestapelt sind.

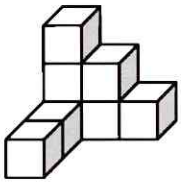

Bauplan

3	2	1
1		
1		

Aufgabe 1:

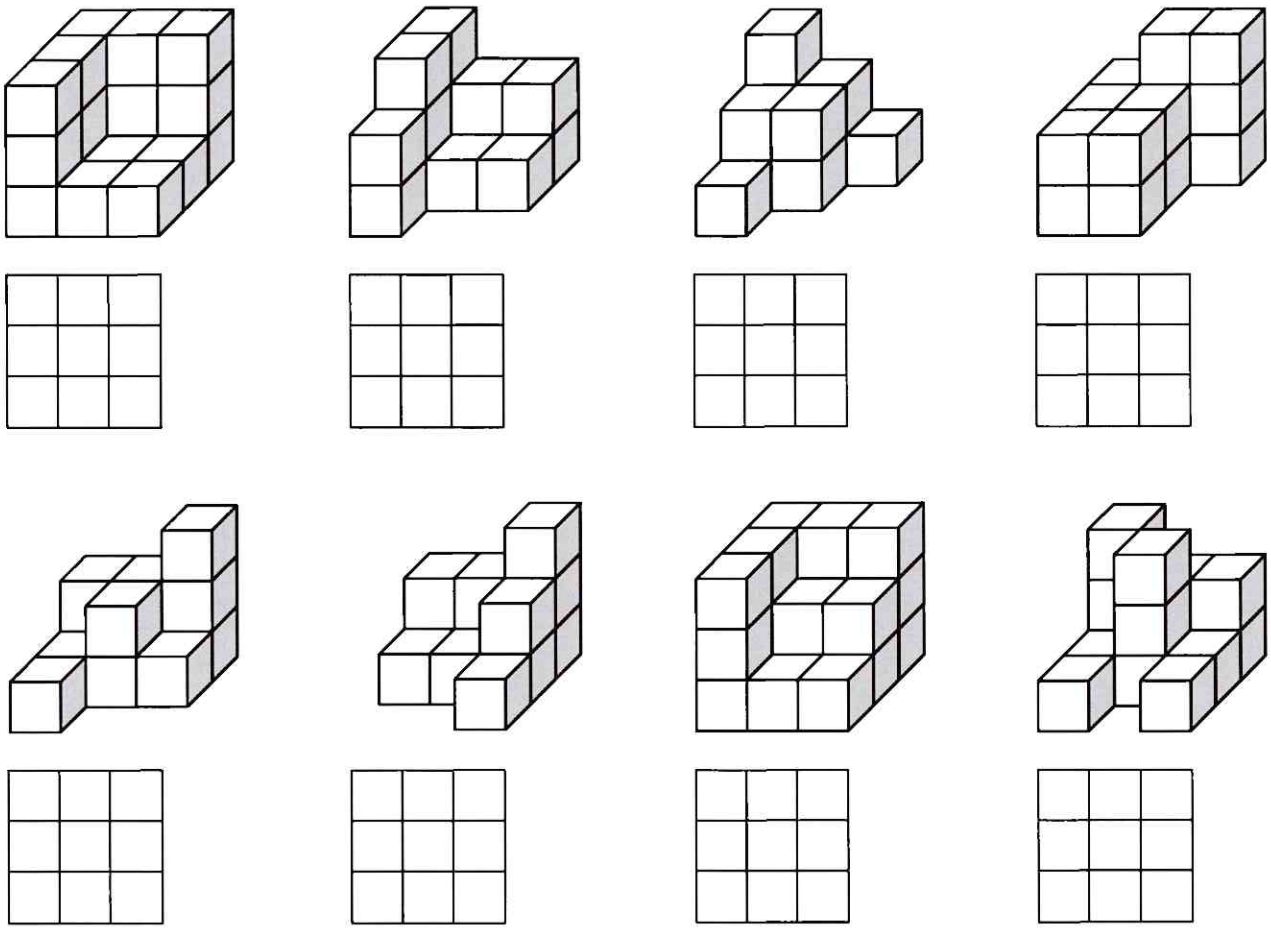

Fülle die Baupläne aus.

Aufgabe 2:

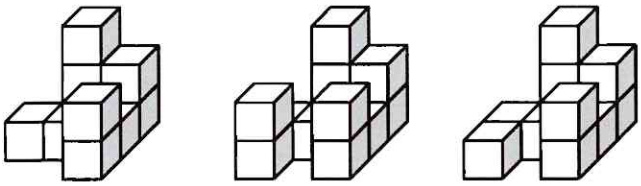

Verbinde die Würfelgebäude mit dem richtigen Bauplan.

	3	2
1	1	1
2		2

	3	2
1	1	1
1		2

	3	2
1	1	1
		2

© Matobe-Verlag – Nicole Kunz – Tel.: 02951-938973 – www.matobe-verlag.de

Baupläne von Würfelgebäude

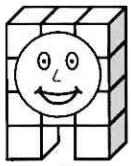

Diese Aufgaben sind für Profis.

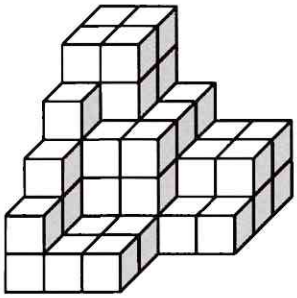

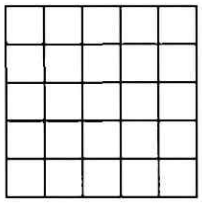

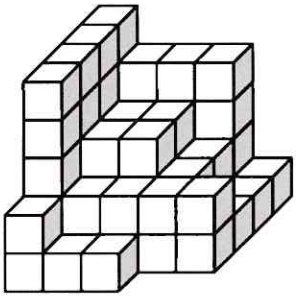

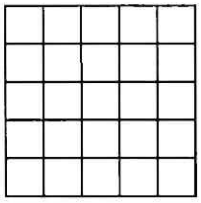

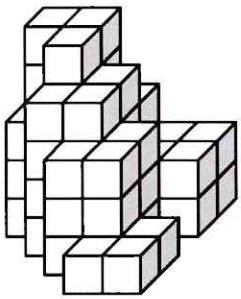

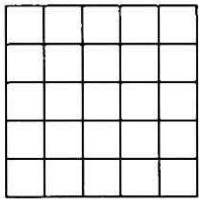

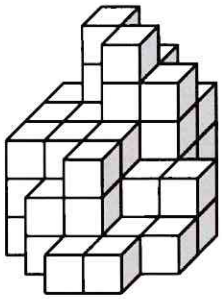

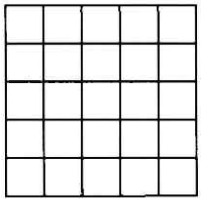

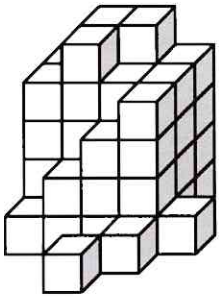

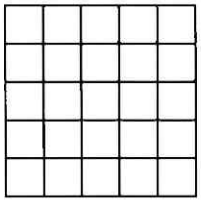

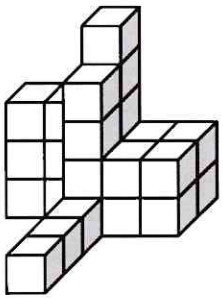

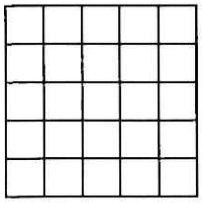

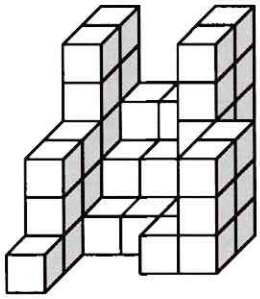

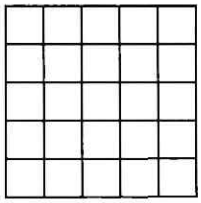

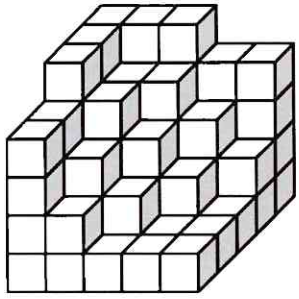

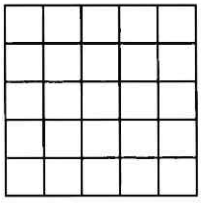

Schaffst du es die Baupläne auszufüllen?

© Matobe-Verlag – Nicole Kunz – Tel.: 02951-938973 – www.matobe-verlag.de

Baupläne von Würfelgebäude

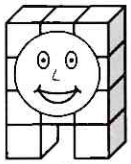

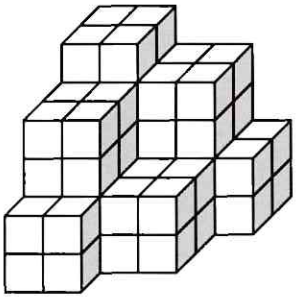

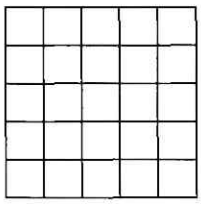

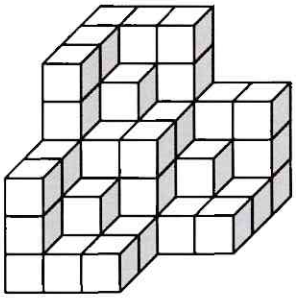

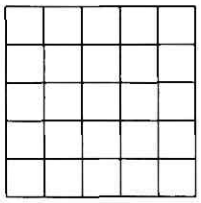

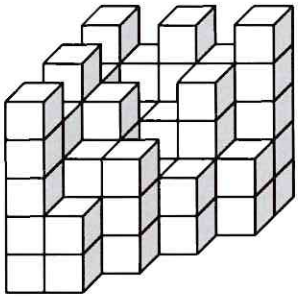

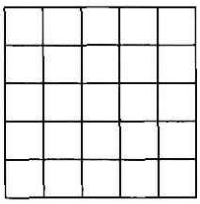

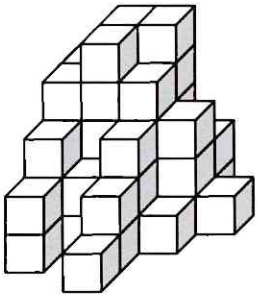

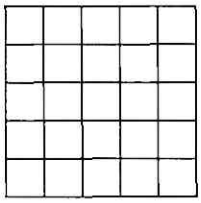

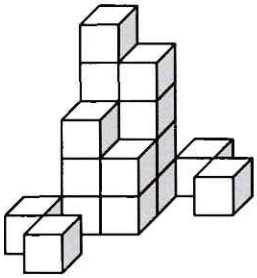

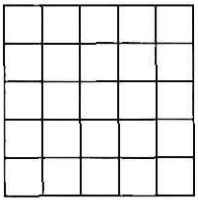

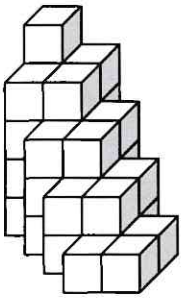

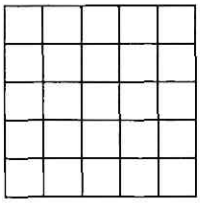

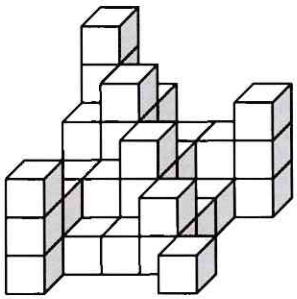

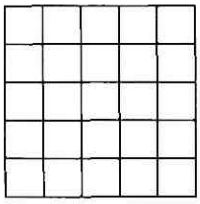

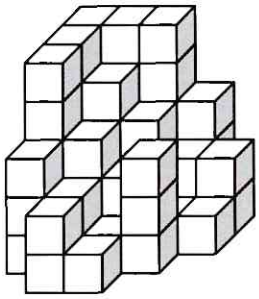

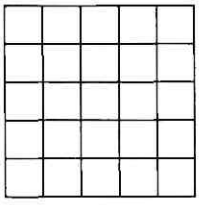

Diese Aufgaben sind für Profis.

Schaffst du es die Baupläne auszufüllen?

© Matobe-Verlag – Nicole Kunz – Tel.: 02951-938973 – www.matobe-verlag.de